Party

KS1 Maths

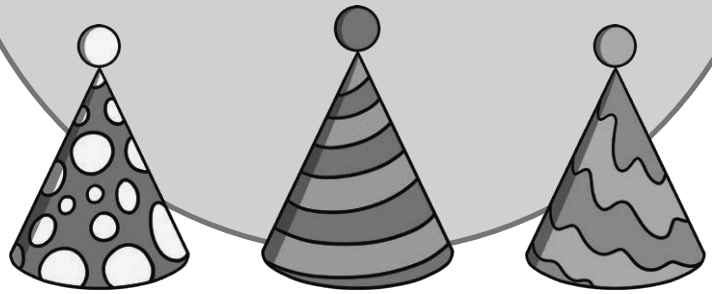

Activity 1

Q1:

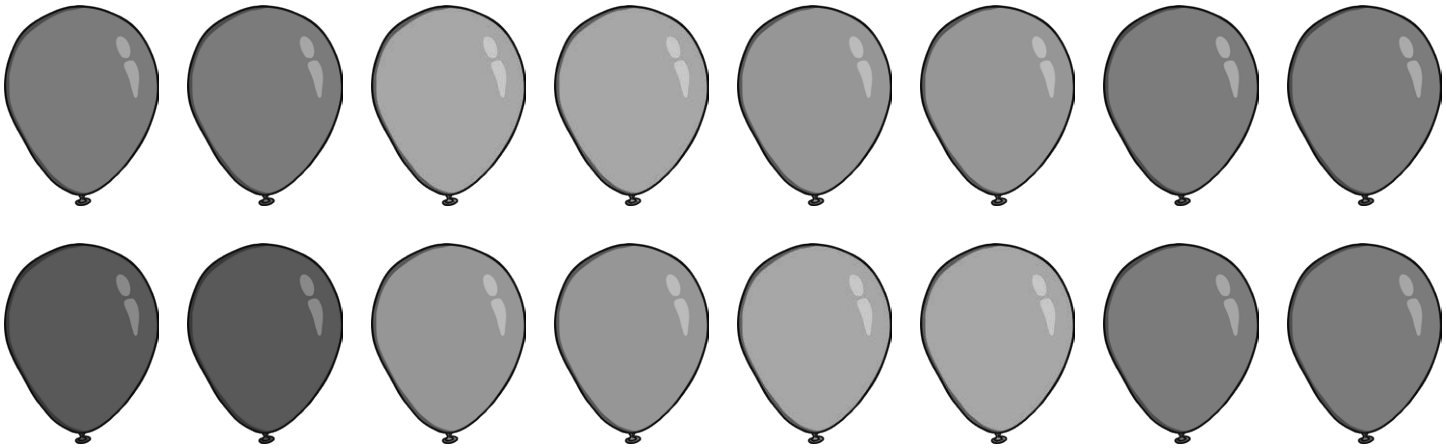

How many balloons are there?

Count in twos to find the total. _____

Q2:

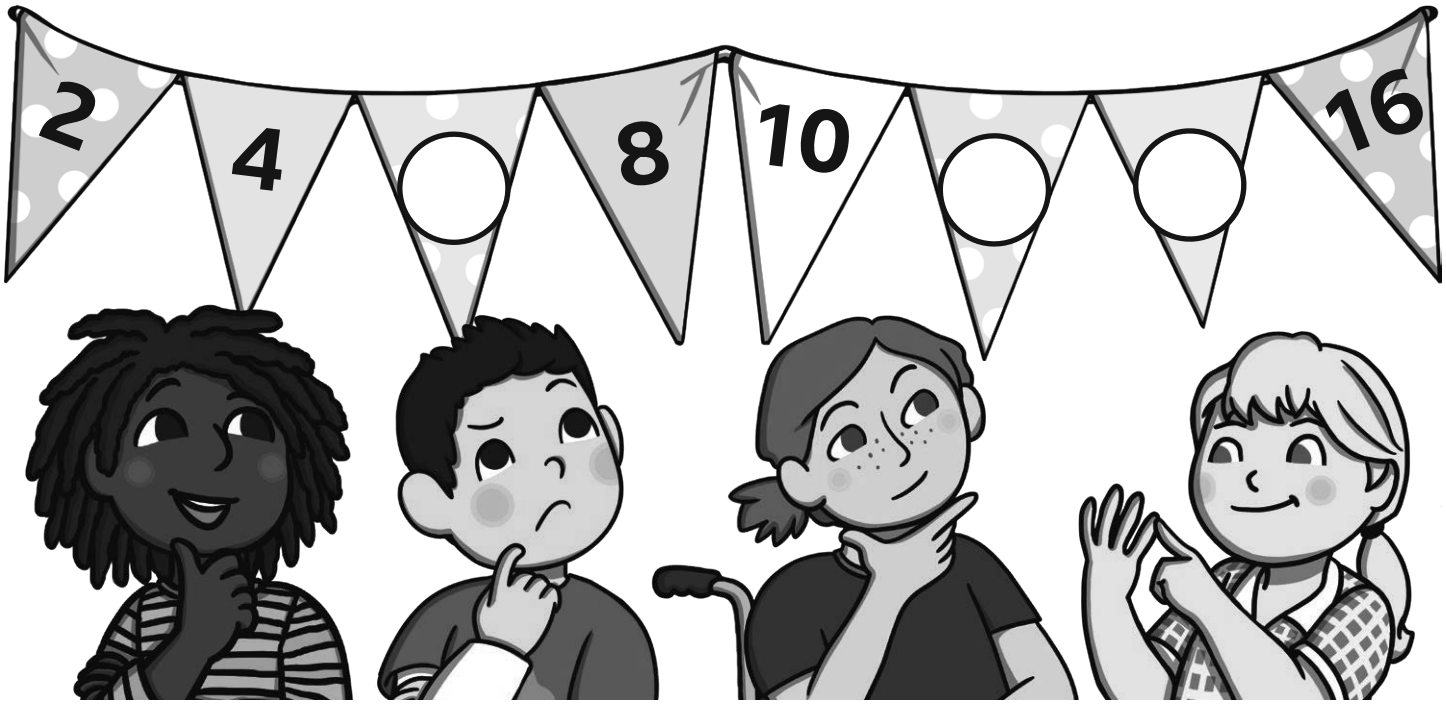

Count in twos to fill in the missing numbers.

Activity 2

Q3:

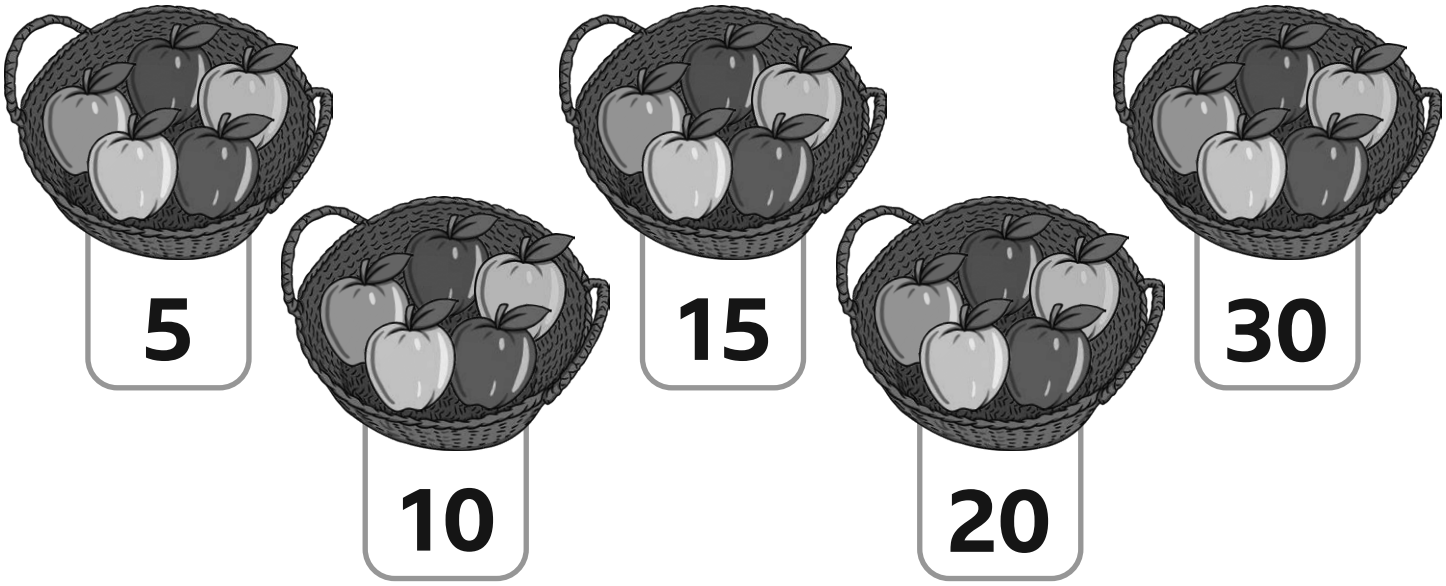

Rhys counted the apples in fives.
Find the odd one out and write the correct number.

Is there a pattern that helped you?

Q4:

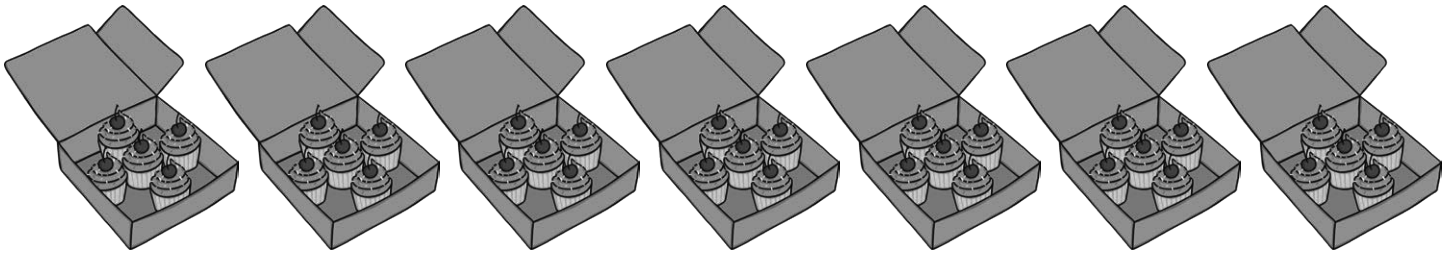

There are 5 cakes in each box.

How many cakes are there altogether?

Activity 3

Q5: True or false?

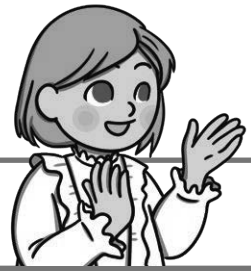

There are 90 balls in total.

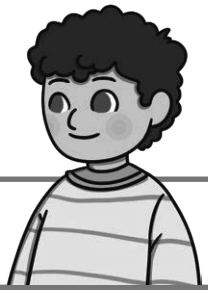

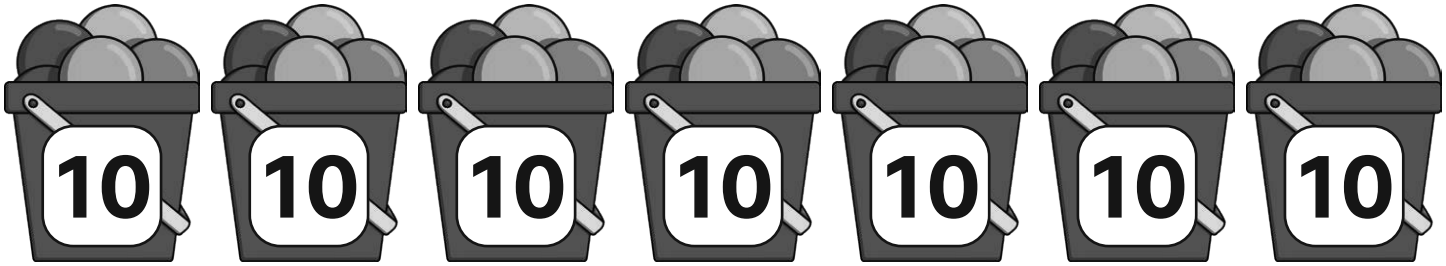

True ☐ **False** ☐

Q6:

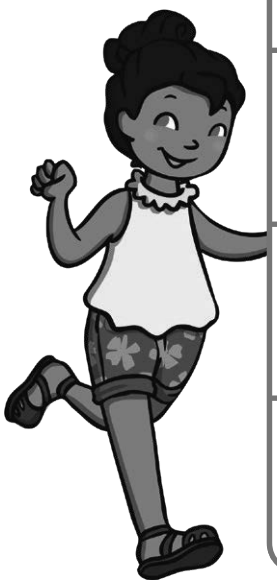

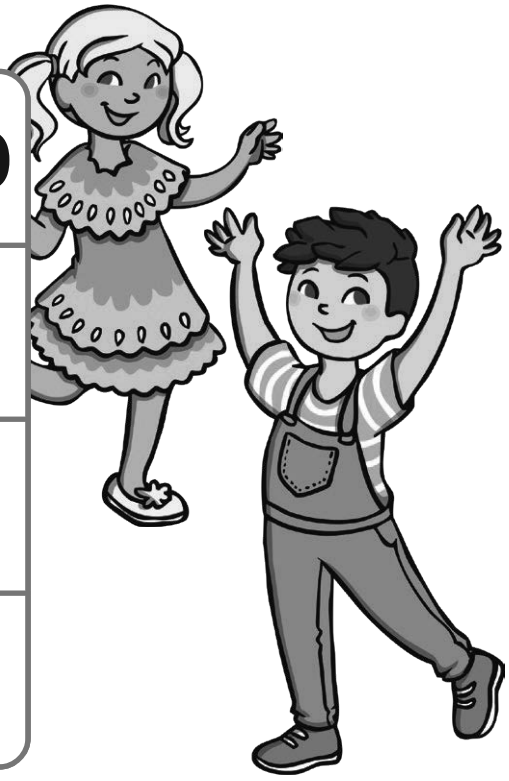

Colour a path on the dance floor to show steps of ten from 10 to 100.

10	20	25	100
5	30	35	90
15	40	45	80
55	50	60	70

Activity 4

Q7: The sweets have been arranged in arrays.
Count in steps of 2, 5 or 10 to find the totals.

a.

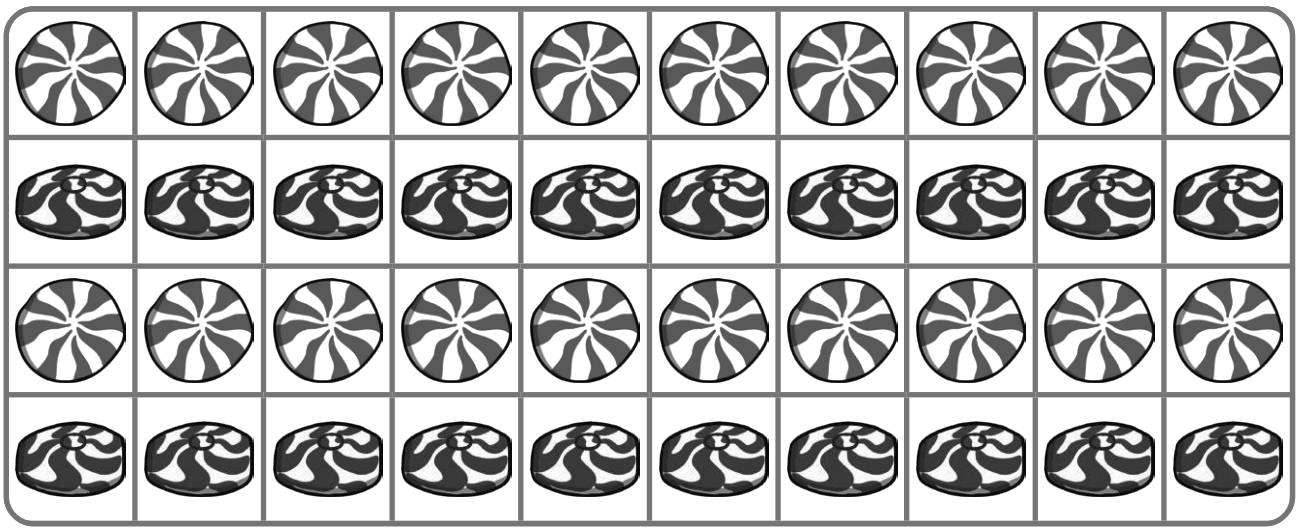

b.

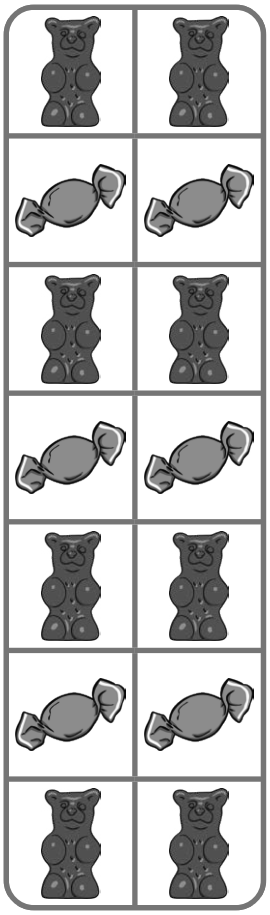

c.

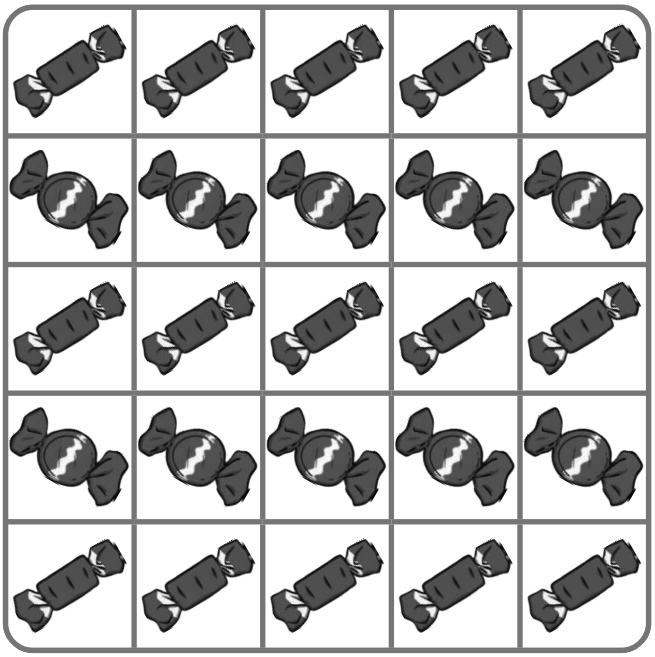

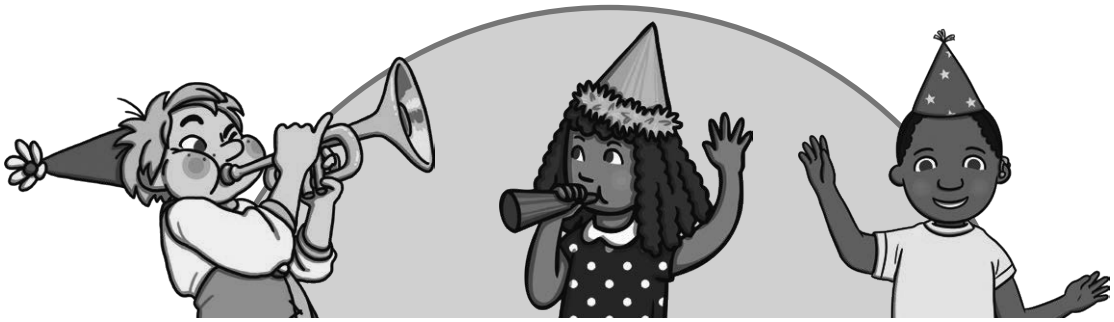

Party

KS1 Maths Answers

Activity 1

Q1:

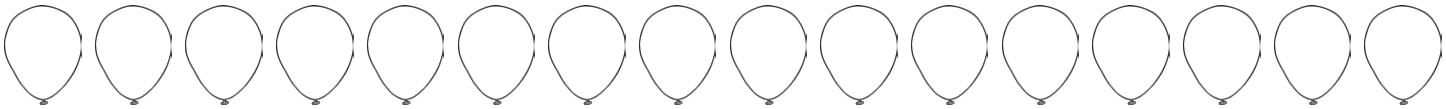

How many balloons are there? Count in twos to find the total.

16

Q2:

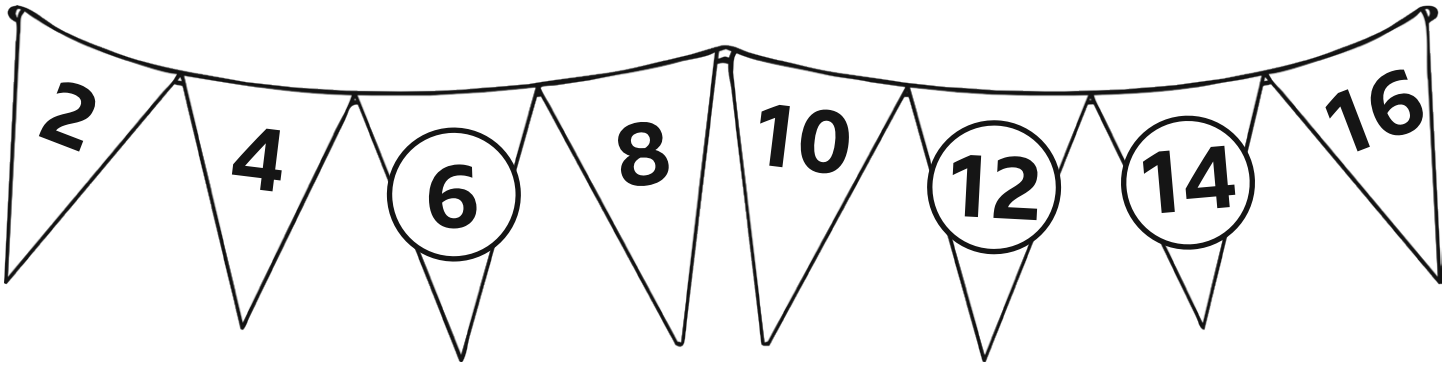

Count in twos to fill in the missing numbers.

Activity 2

Q3: Rhys counted the apples in fives.
Find the odd one out and write the correct number. **25**

Q4:

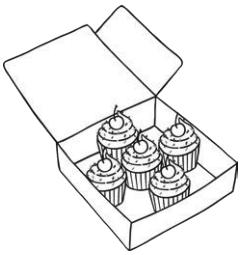

There are 5 cakes in each box.

How many cakes are there altogether? **35**

Activity 3

Q5:

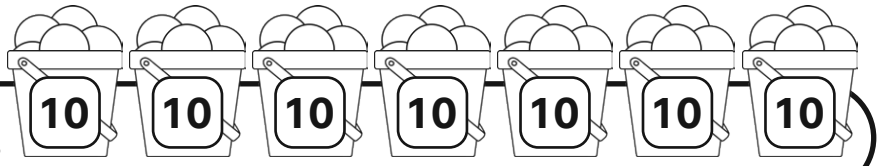

True or false?

There are 90 balls in total.

True ☐ **False** ☒

Q6:

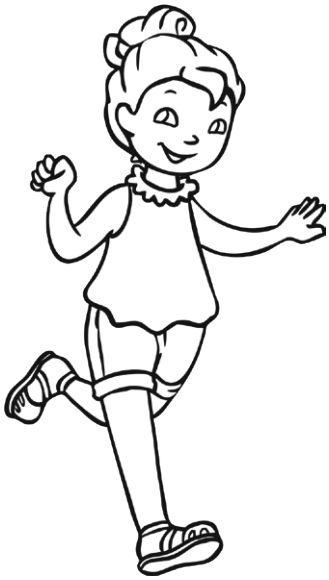

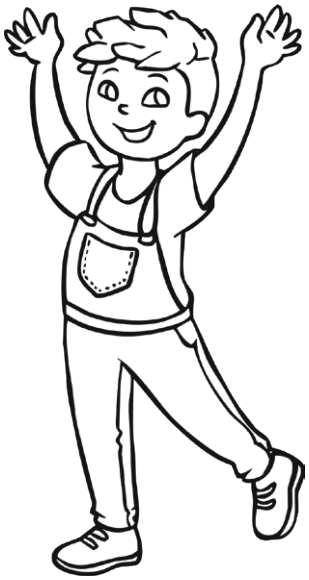

Colour a path on the dance floor to show steps of ten from 10 to 100.

10	20	25	100
5	30	35	90
15	40	45	80
55	50	60	70

Activity 4

Q7:

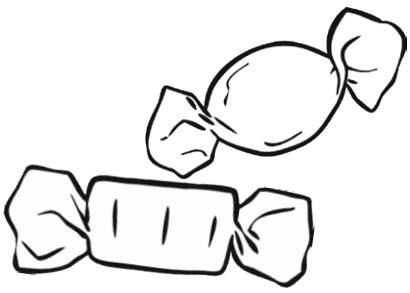

The sweets have been arranged in arrays. Count in steps of 2, 5 or 10 to find the totals.

a. 40

b. 14

c. 25