11.1.22

LO: to measure in g and kg

Complete the part whole model.

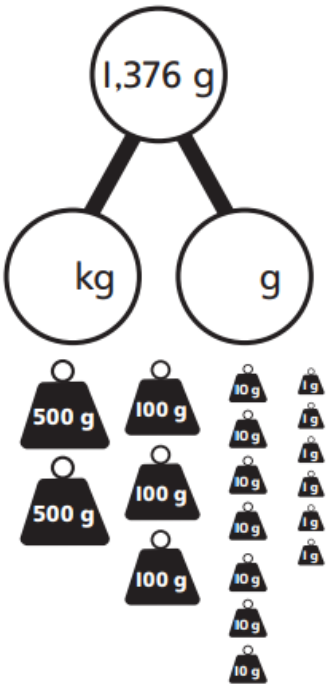

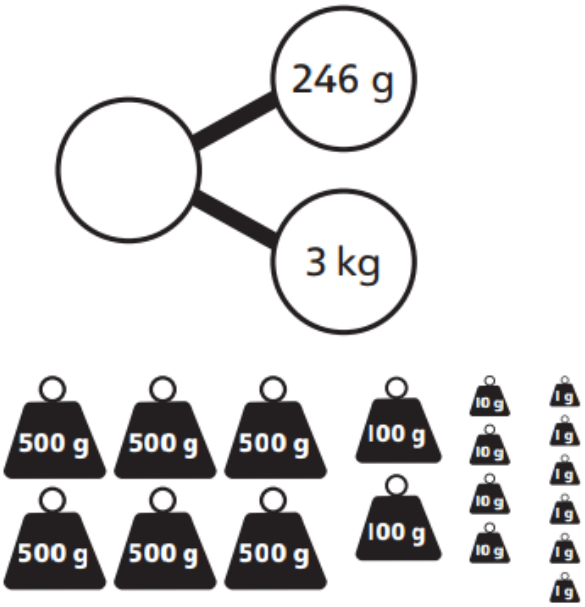

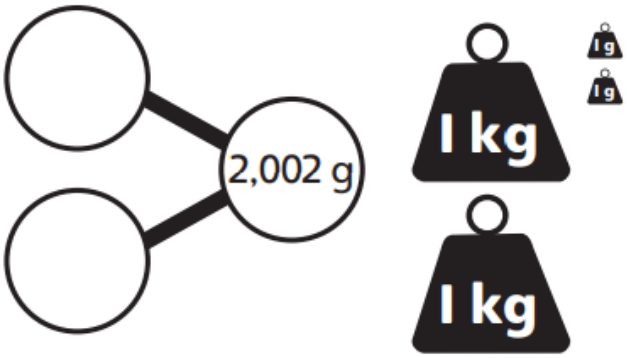

Draw a line to show the mass of each item.

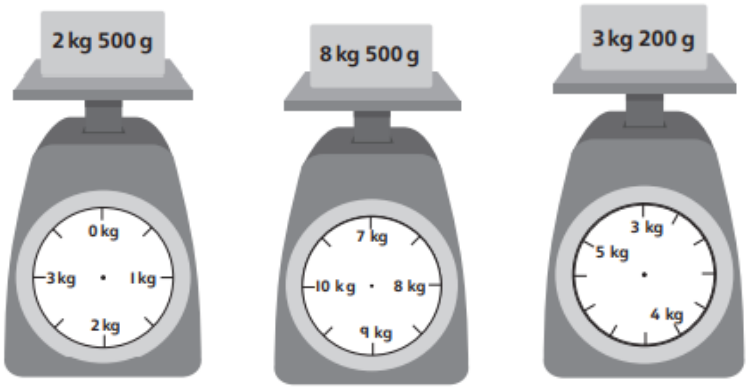

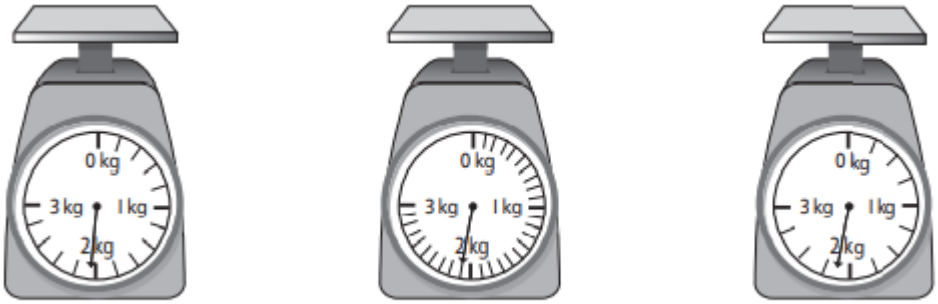

Match the amounts to the scale readings.

2kg 100g

2kg 50g

2 kg 125g

Order the mass from lowest to highest.

a) 1,540 g 1 kg 500 g 2 kg 1,999 g

lowest [ ] [ ] [ ] [ ] highest

b) 1,010 g 1 kg 100 g 1,110 g 1,001 g

lowest [ ] [ ] [ ] [ ] highest

c) 1,777 g 1 kg 707 g 1 kg 700 g 1,070 g

lowest [ ] [ ] [ ] [ ] highest

Estimate the mass shown by each arrow.

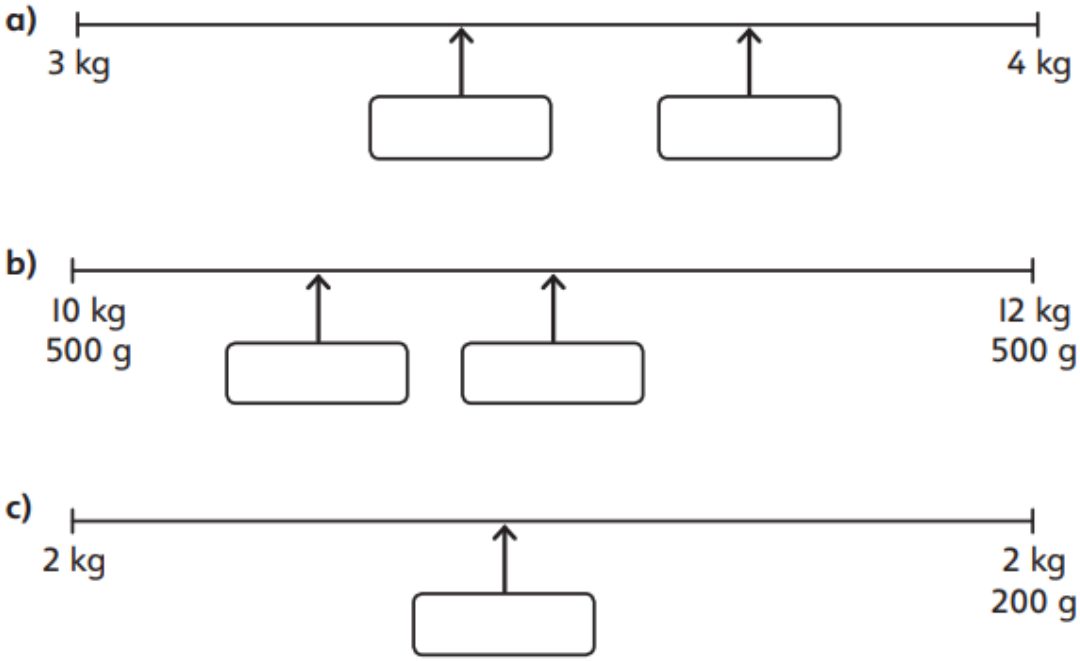

Estimate the mass shown by each arrow.

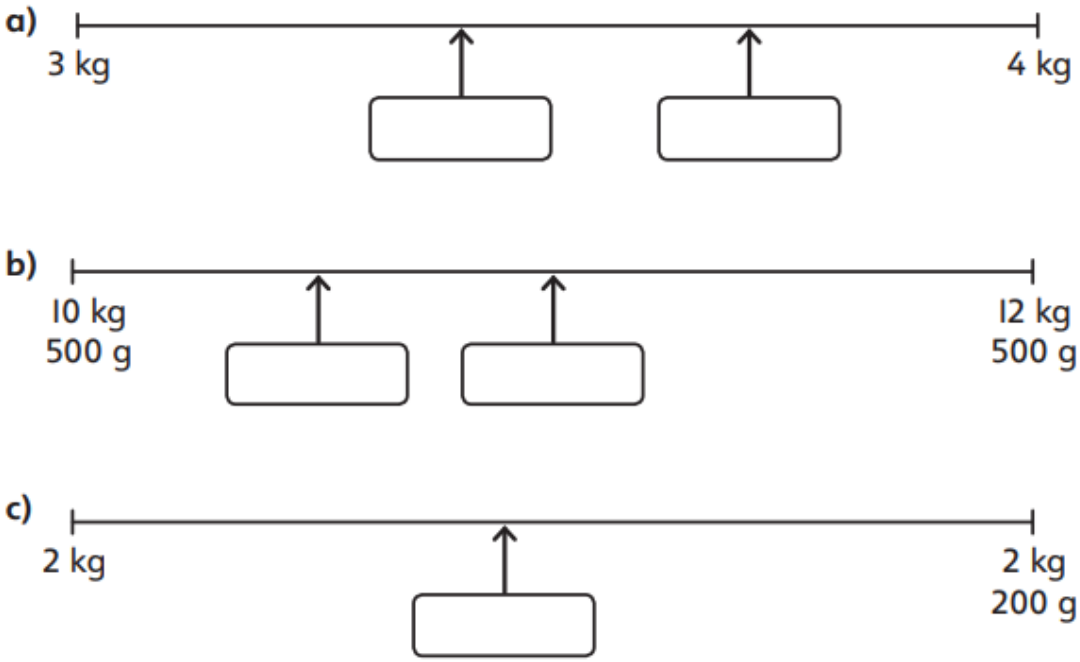