Monsters Number Recognition

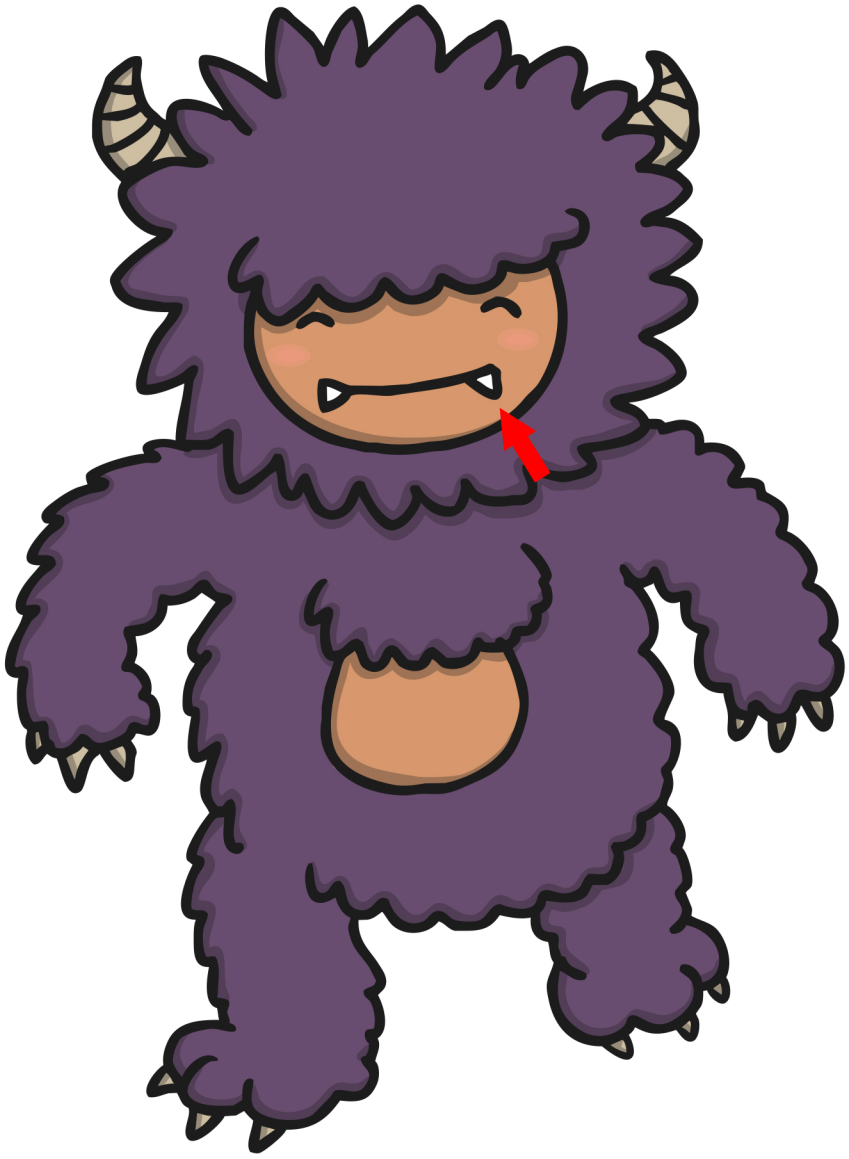

This monster likes to eat the number 1. Can you draw a line from all of the number 1s into the monsters mouth?

9

8 1 3 1

4 3

7

1

6 6

1 1

7 7

2

5

1

twinkl www.twinkl.co.uk

Monsters Number Recognition

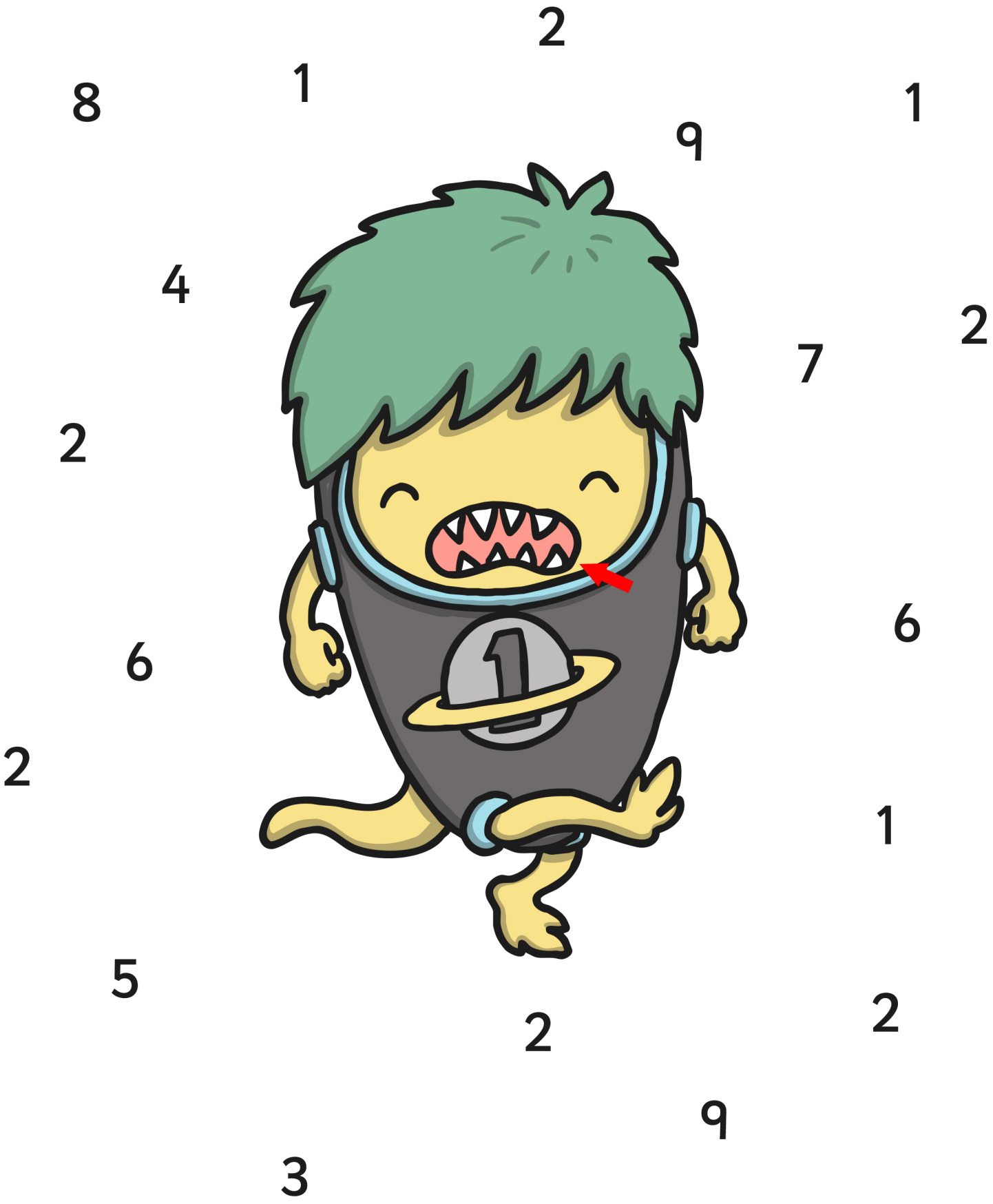

This monster likes to eat the number 2. Can you draw a line from all of the number 2s into the monsters mouth?

twinkl www.twinkl.co.uk

Monsters Number Recognition

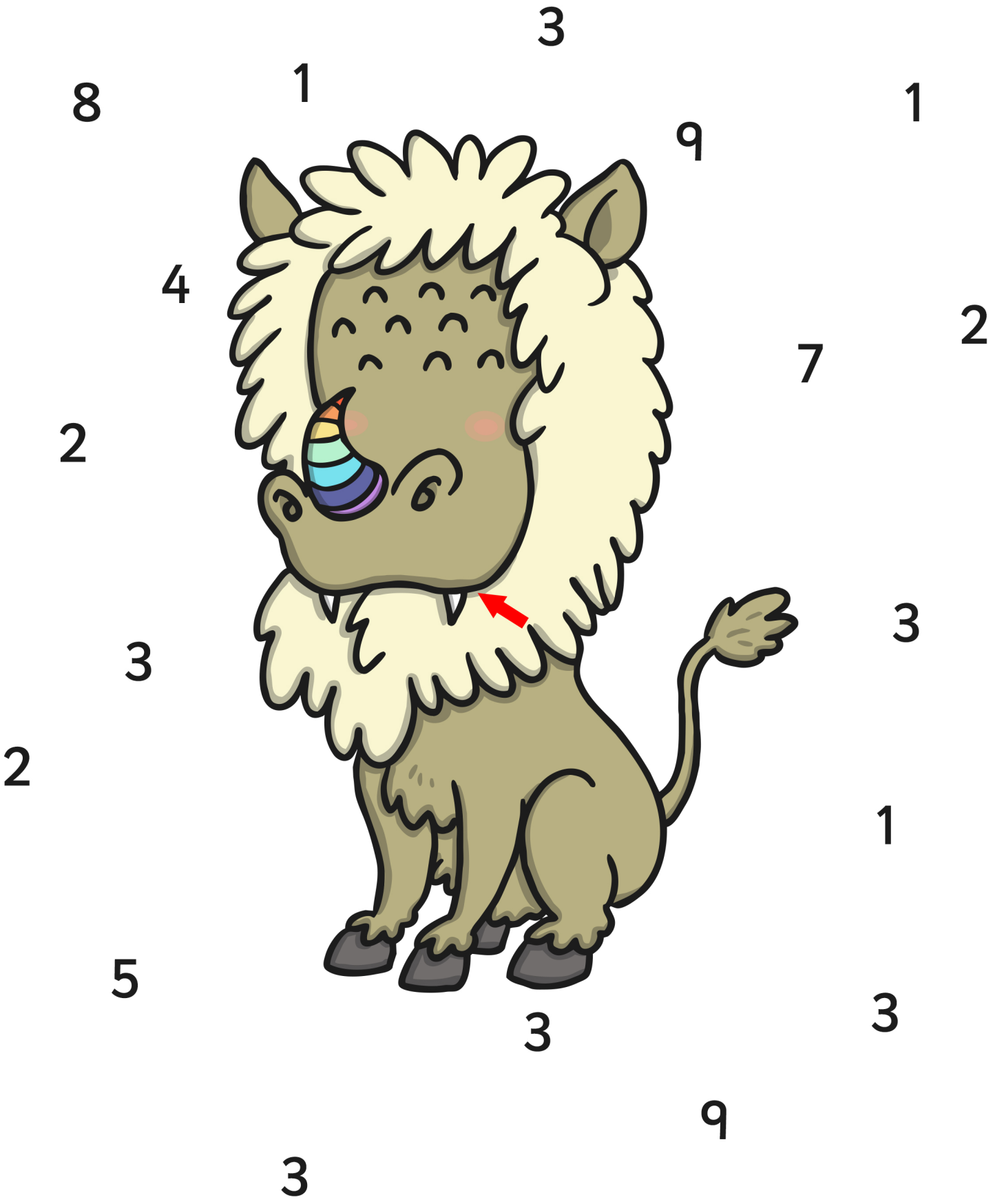

This monster likes to eat the number 3. Can you draw a line from all of the number 3s into the monsters mouth?

twinkl www.twinkl.co.uk

Monsters Number Recognition

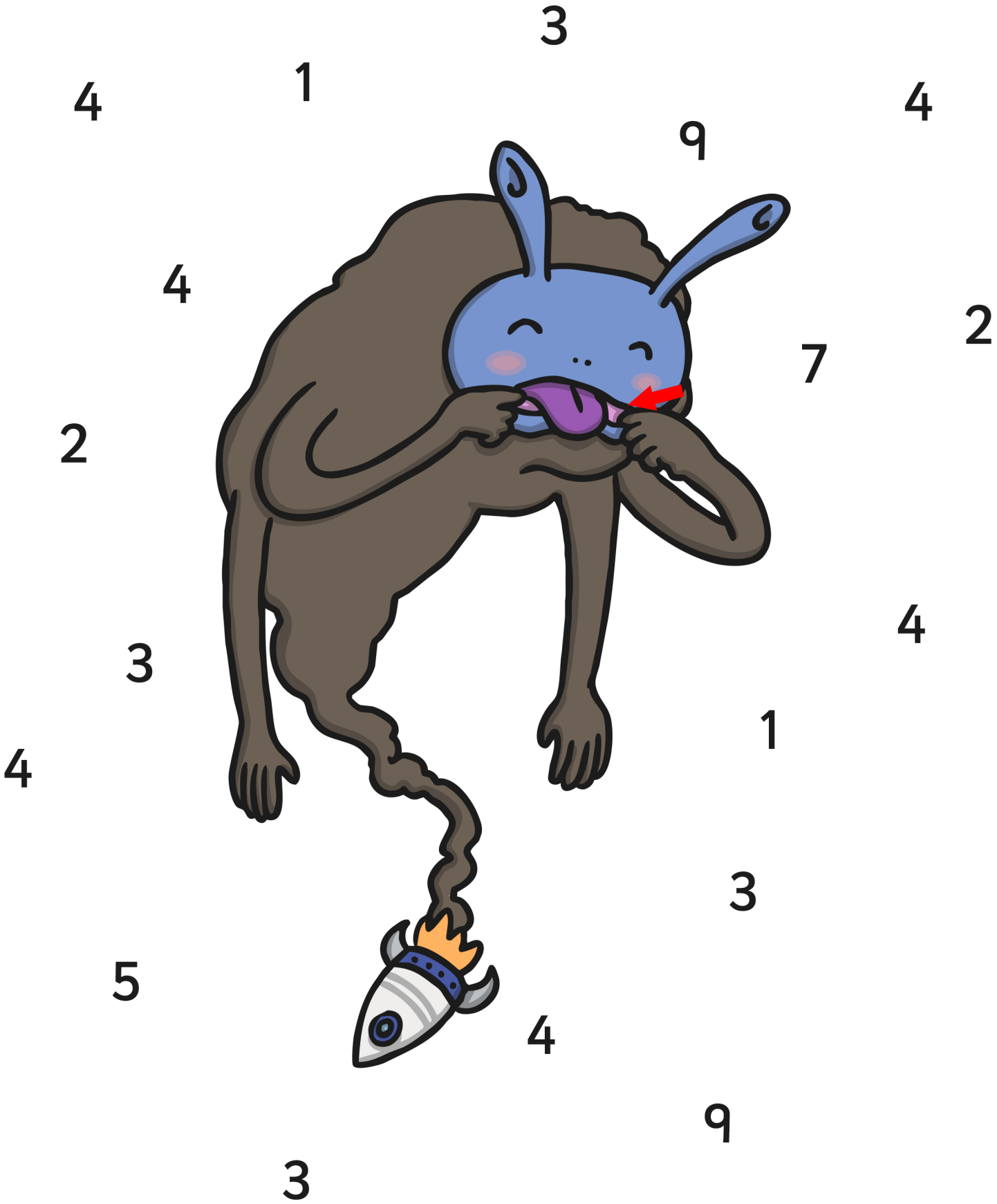

This monster likes to eat the number 4. Can you draw a line from all of the number 4s into the monsters mouth?

twinkl www.twinkl.co.uk

Monsters Number Recognition

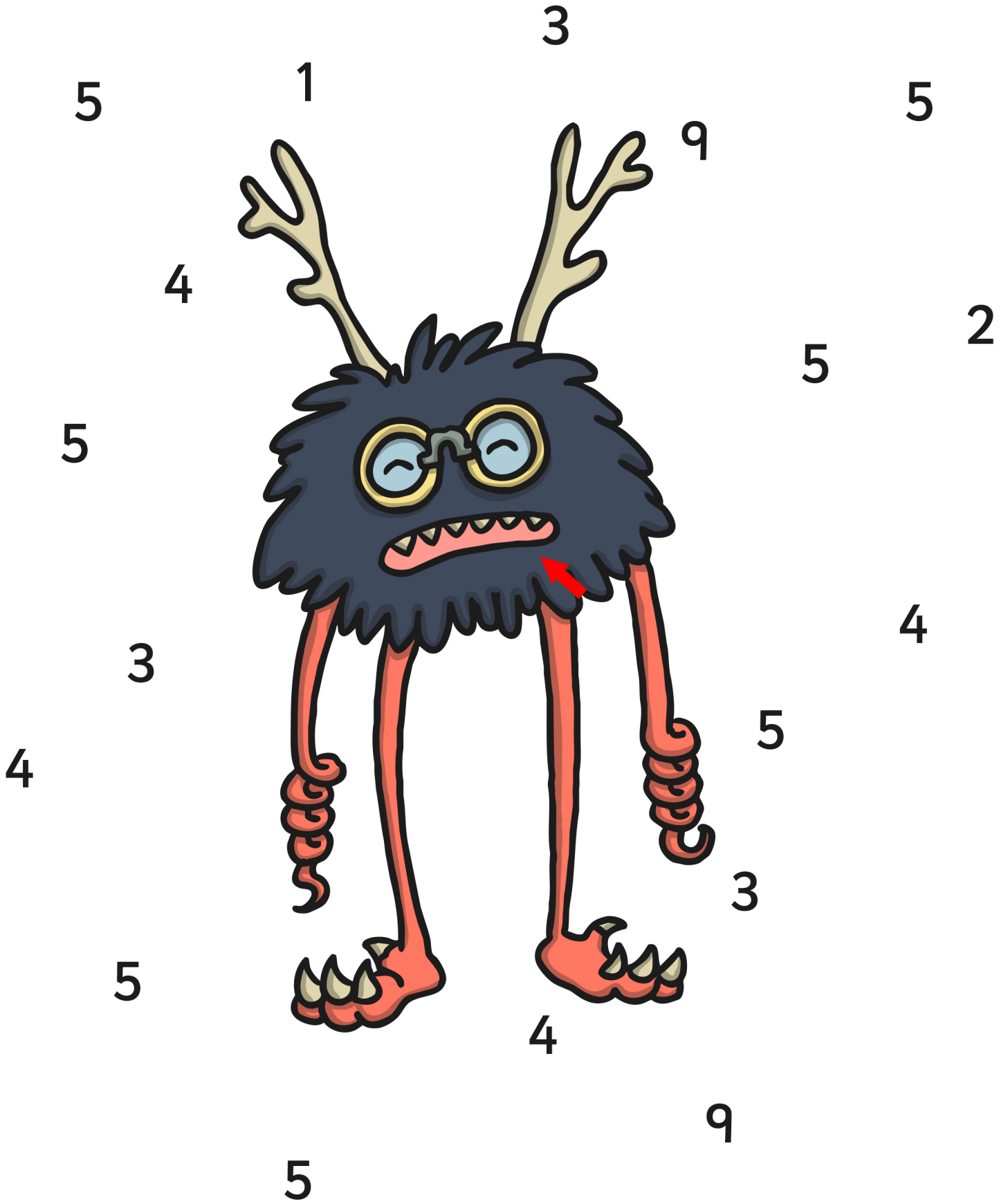

This monster likes to eat the number 5. Can you draw a line from all of the number 5s into the monsters mouth?

twinkl www.twinkl.co.uk

Monsters Number Recognition

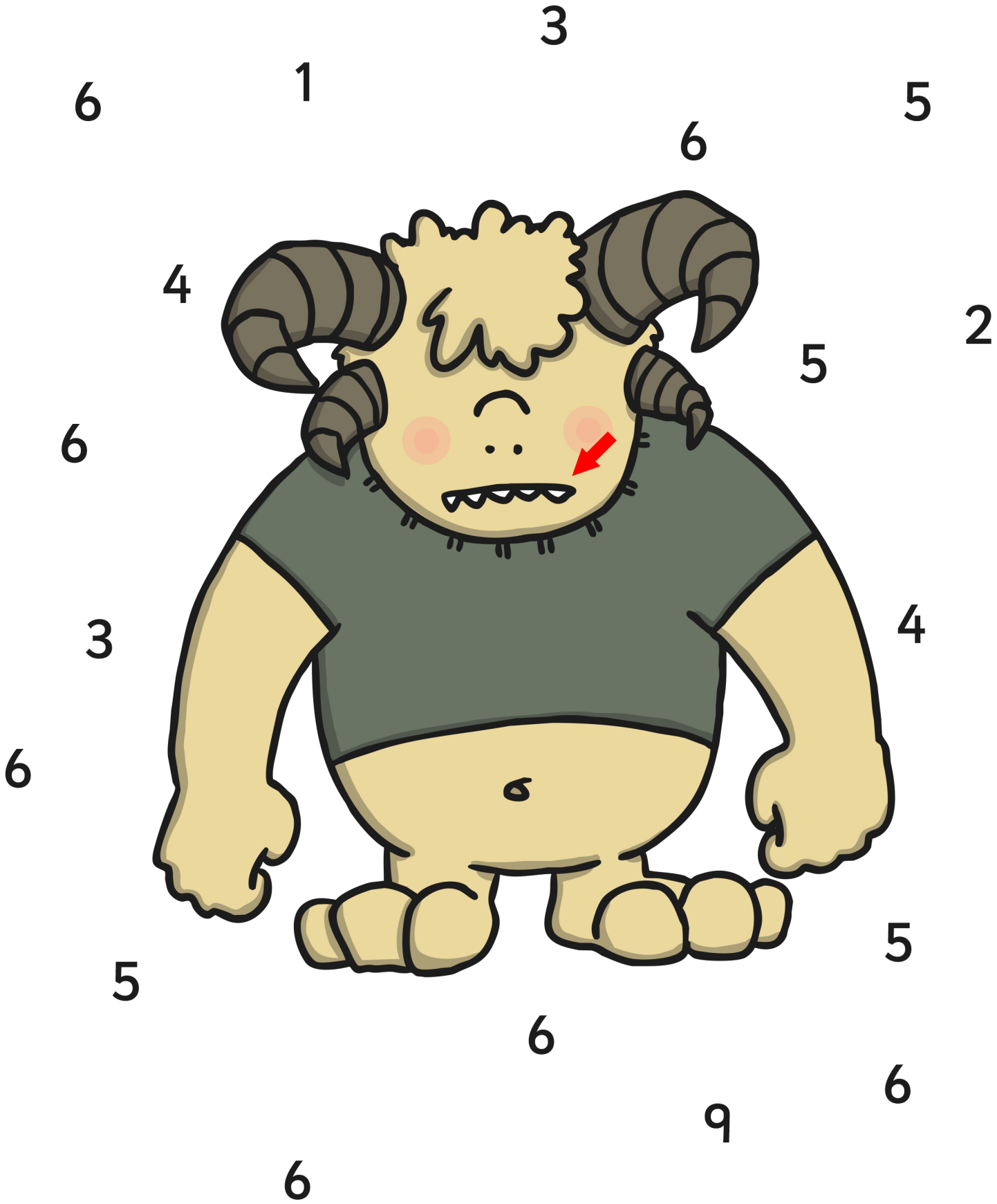

This monster likes to eat the number 6. Can you draw a line from all of the number 6s into the monsters mouth?

twinkl www.twinkl.co.uk

Monsters Number Recognition

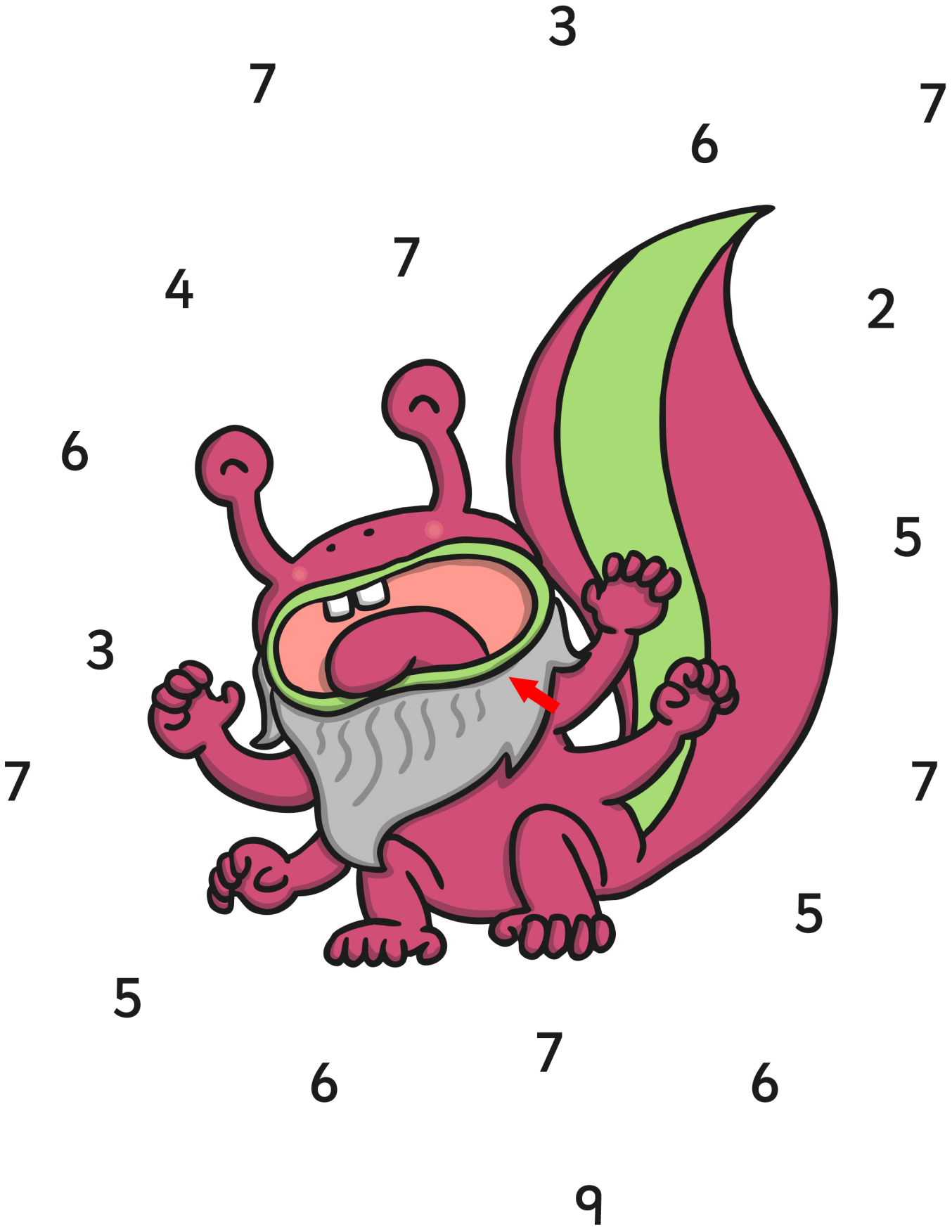

This monster likes to eat the number 7. Can you draw a line from all of the number 7s into the monsters mouth?

twinkl www.twinkl.co.uk

Monsters Number Recognition

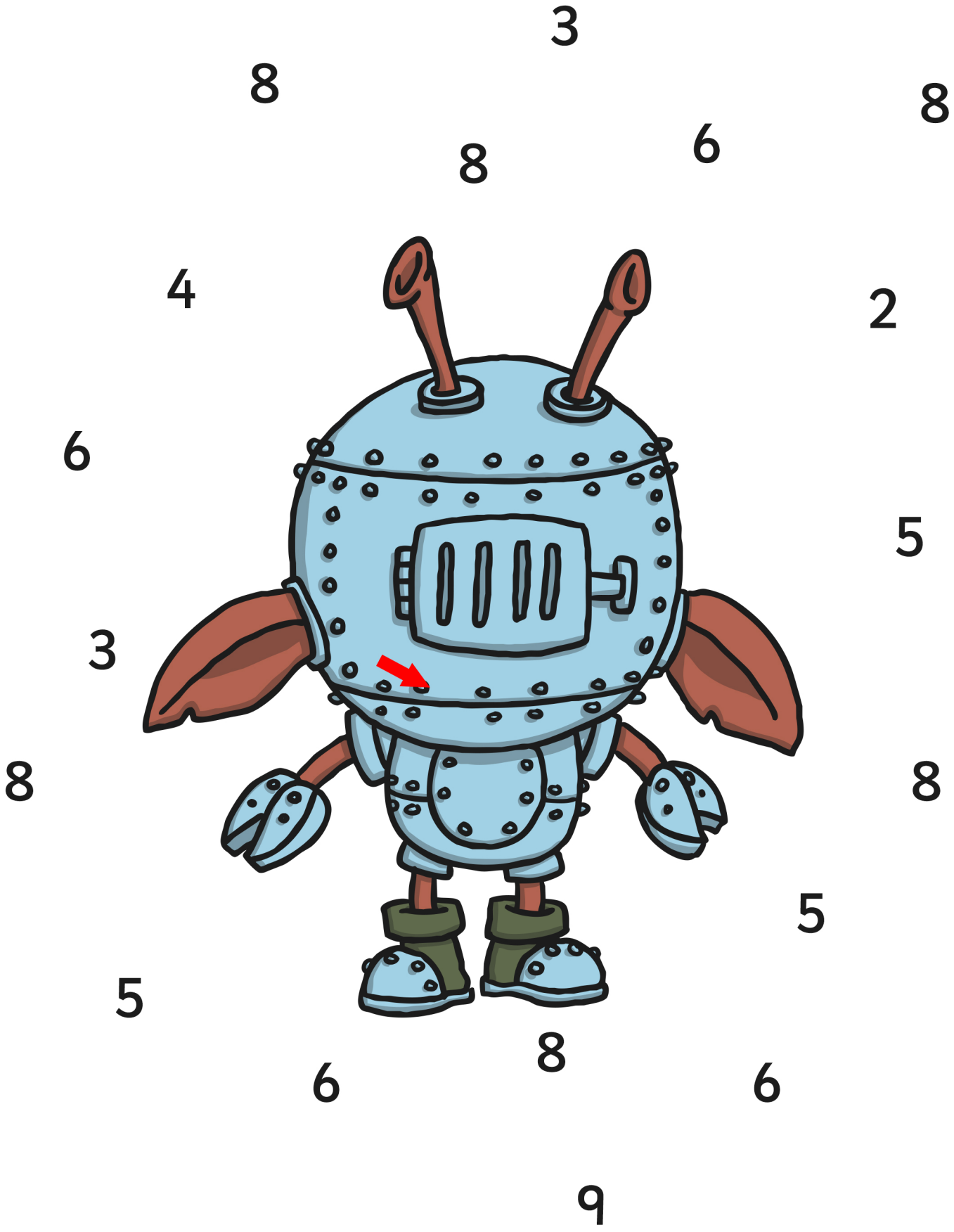

This monster likes to eat the number 8. Can you draw a line from all of the number 8s into the monsters mouth?

twinkl www.twinkl.co.uk

Monsters Number Recognition

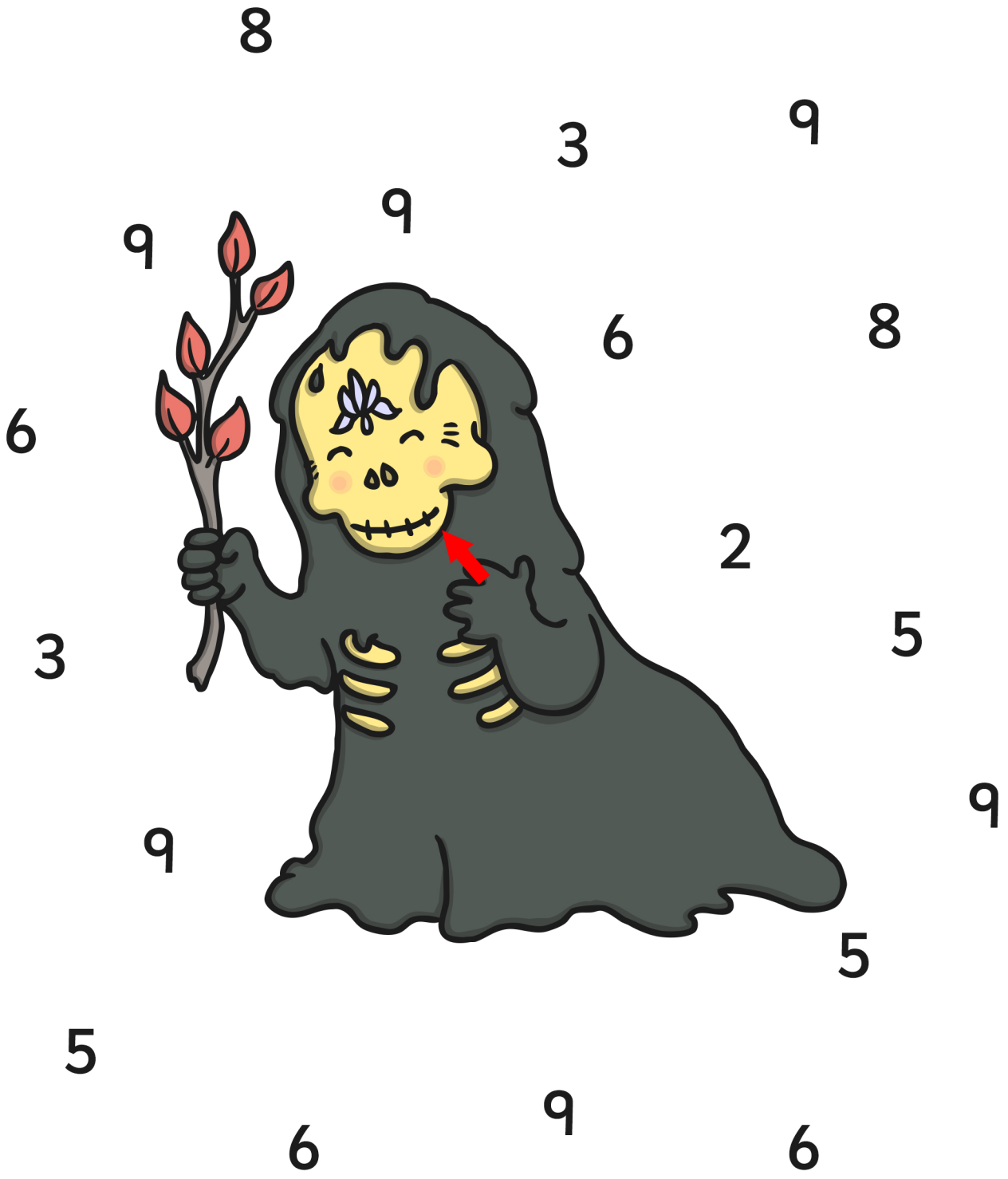

This monster likes to eat the number 9. Can you draw a line from all of the number 9s into the monsters mouth?

twinkl www.twinkl.co.uk